Garden Birds Bar Graph

Complete the bar graph using the information below and then answer the questions about the graph.

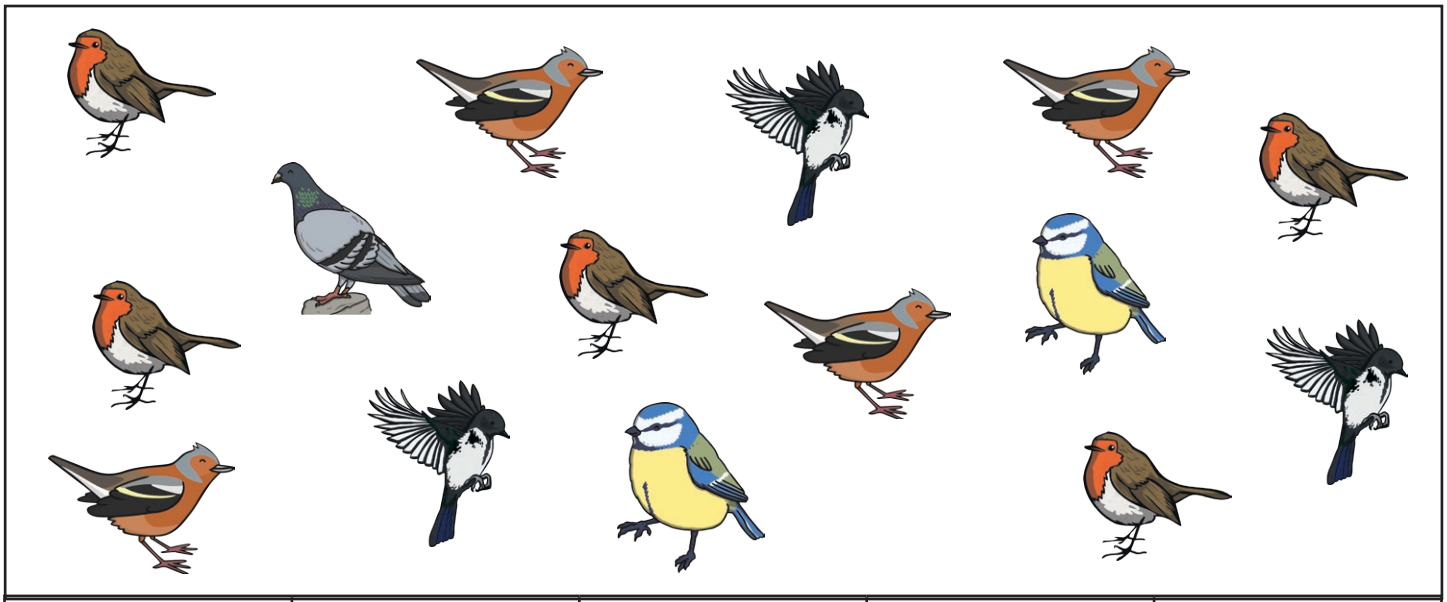

5					
4					
3					
2					
1					
	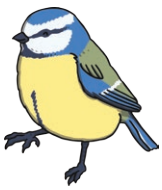	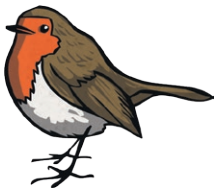	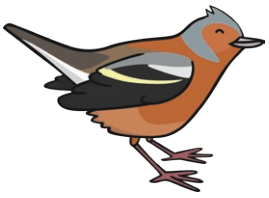	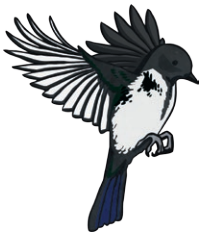	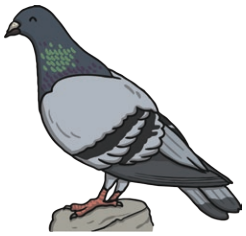

visit twinkl.com

Questions

1. How many were there altogether? _____

2.

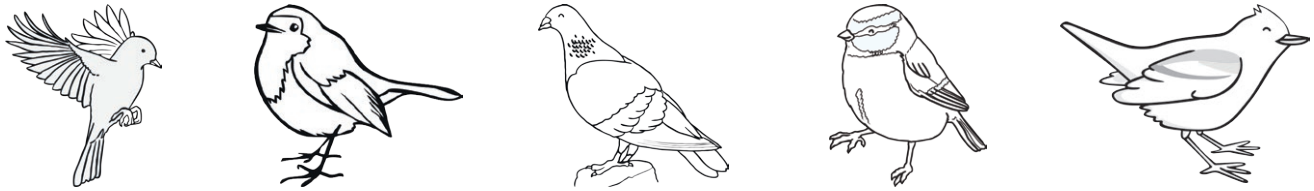

Which garden bird was seen the most? Colour the picture of the garden bird which occurred the most.

3.

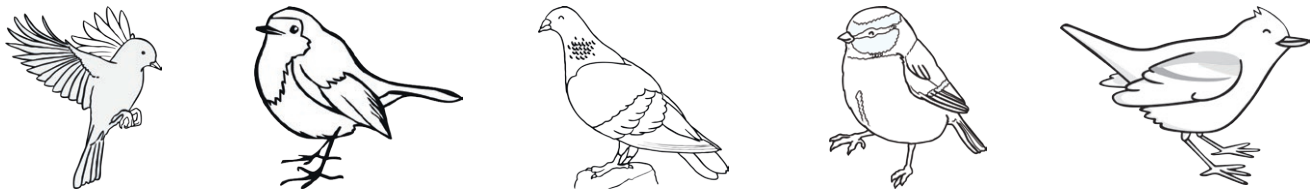

Which garden bird was seen the least? Colour the picture of the garden bird which occurred the least.

visit twinkl.com

Garden Bird Graph

Complete the bar graph using the information below and then answer the questions about the graph.

Garden Bird	Tally
Robin 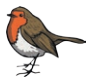	||||
Chaffinch 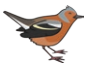	~~||||~~
Magpie 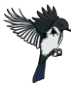	|||
Blue tit 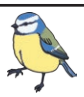	||
Pigeon 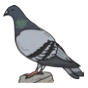	|

5					
4					
3					
2					
1					
	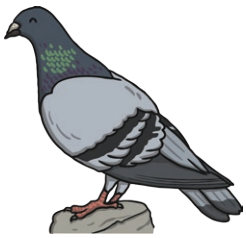	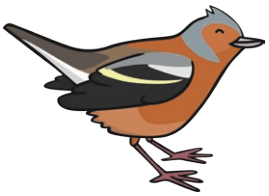	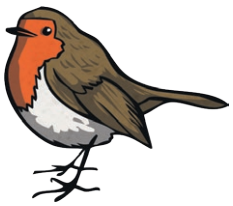	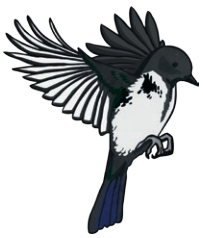	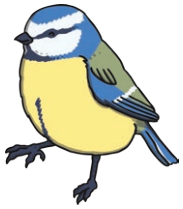

visit twinkl.com

Questions

1.

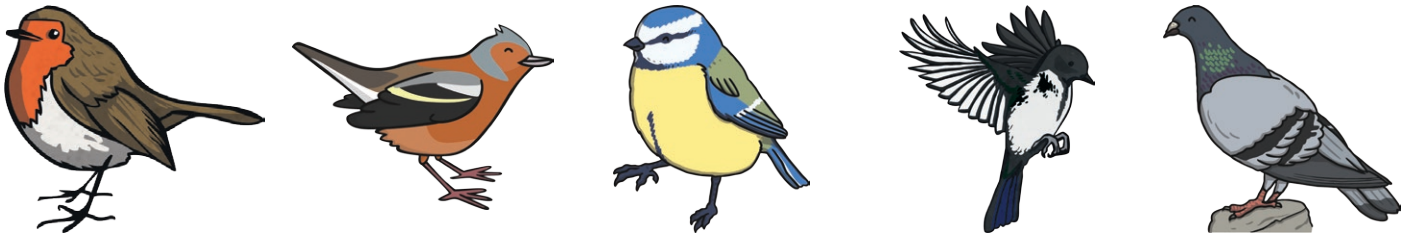

Which garden bird was seen the most?

2.

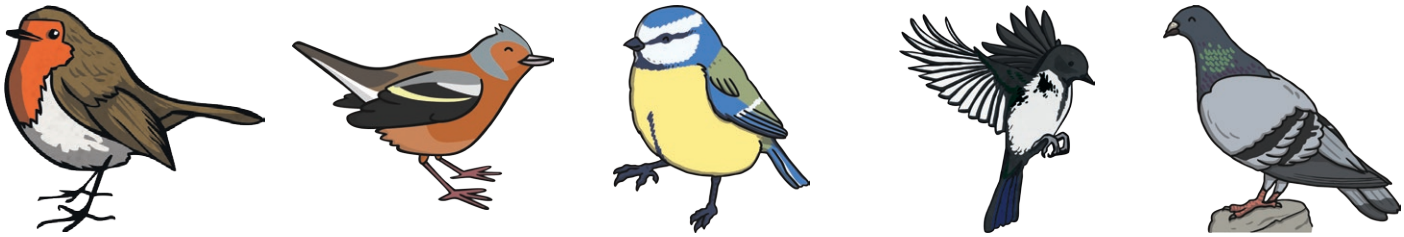

Which garden bird was seen the least?

3. How many were there altogether? _____

4. How many robins and chaffinches were seen? _____

5. How many more robins than blue tits were seen? _____

6. How many fewer pigeons than magpies were seen? _____

visit twinkl.com

Garden Bird Graph

Use the completed graph to answer the questions.

Garden Bird	Tally
Robin 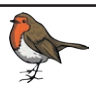	||||
Chaffinch 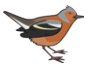	~~||||~~
Magpie 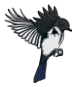	|||
Blue tit 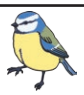	||
Pigeon 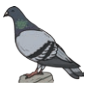	|

5					
4					
3					
2					
1					
	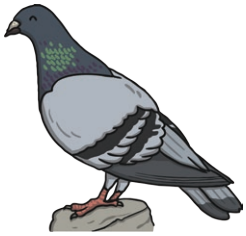	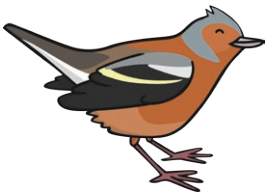	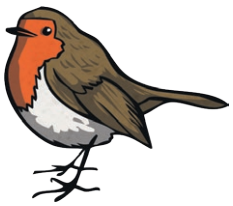	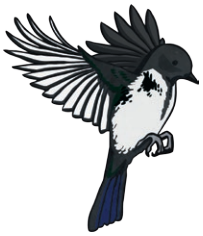	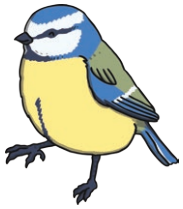

visit twinkl.com

Questions

1.

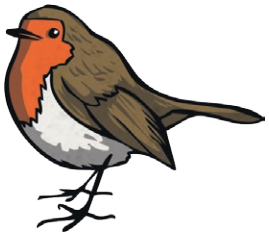

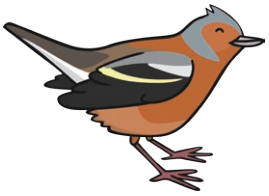

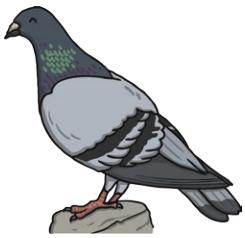

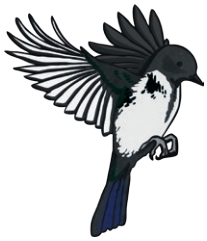

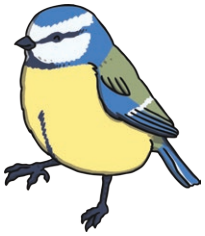

How many of each garden bird were seen?

_____ _____ _____ _____ _____

2. How many were seen altogether? _____

3. Which garden bird was seen the most? _____

4. Which garden bird was seen the least? _____

5. How many more robins than pigeons were seen? _____

6. How many fewer blue tits than robins were seen? _____

7. Which garden bird was seen only once? _____

8. 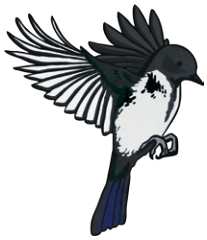 + 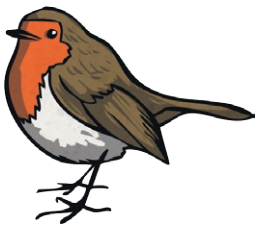 = _____

9. 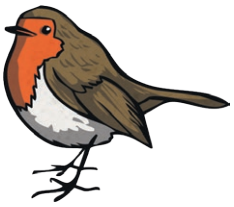 + 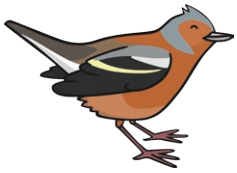 = _____

visit twinkl.com

Answers – Lower Ability

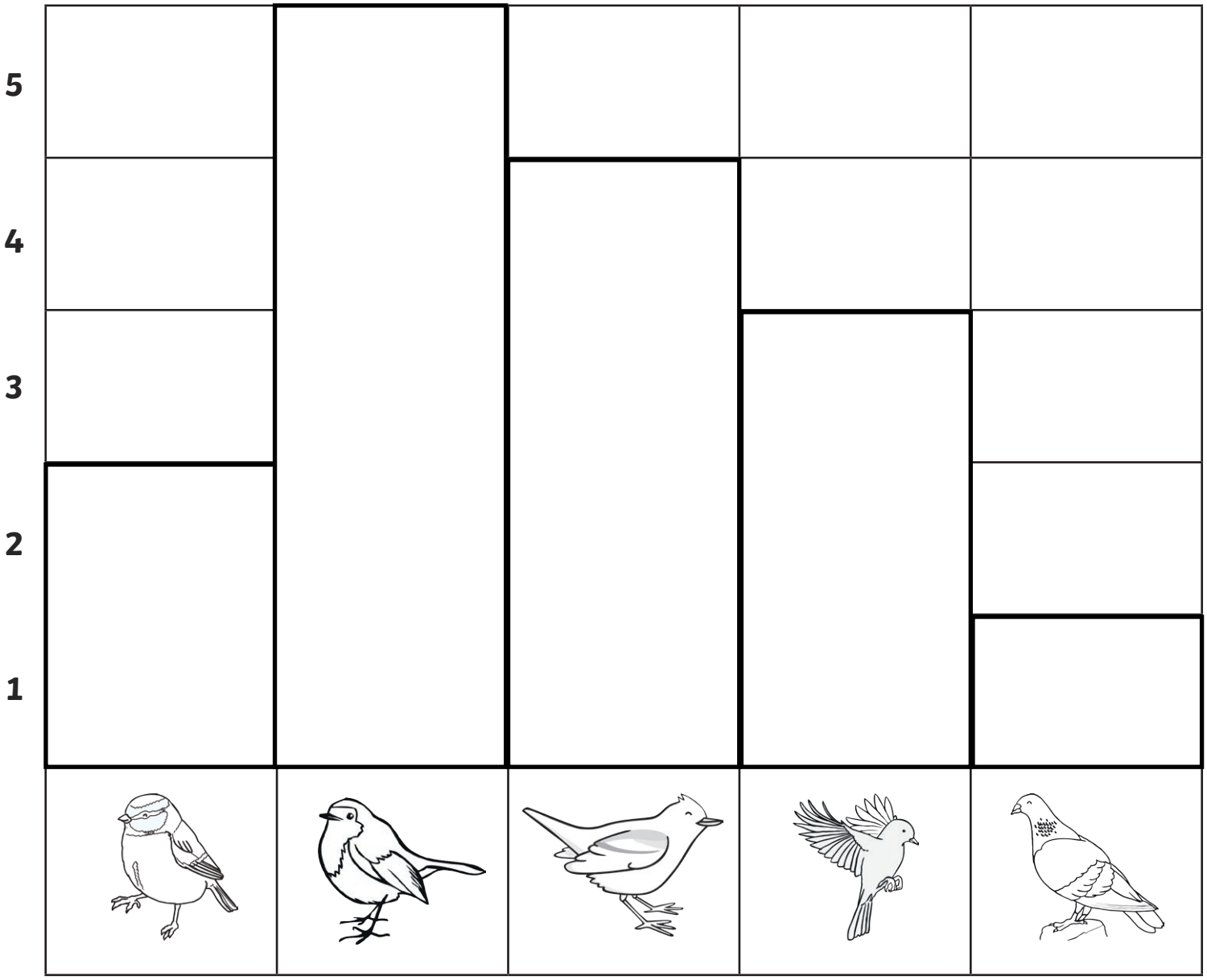

1. 15
2. Robin
3. Pigeon

Answers – Medium Ability

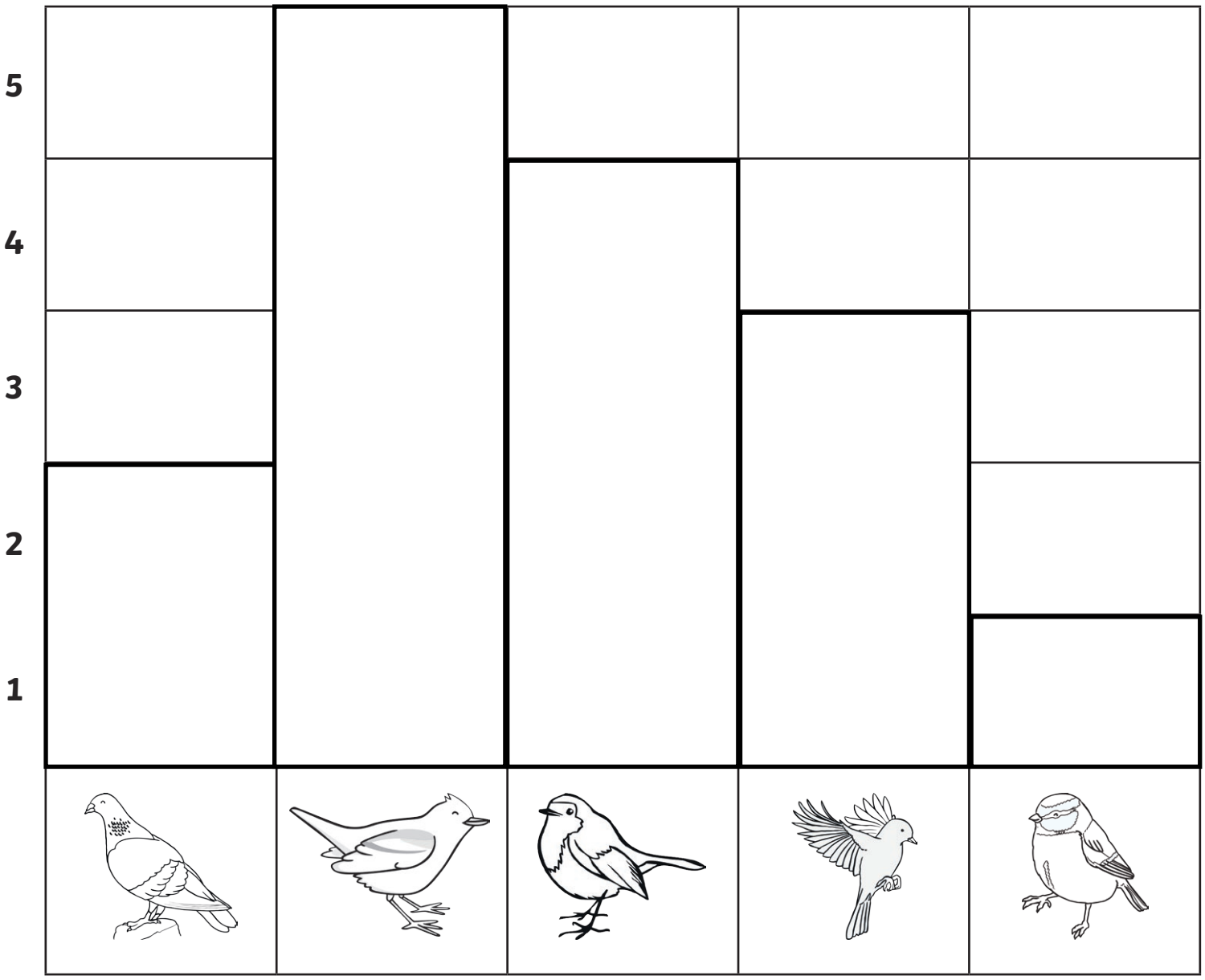

1. Chaffinch
2. Blue tit
3. 15
4. 9
5. 3
6. 1

Answers – Higher Ability

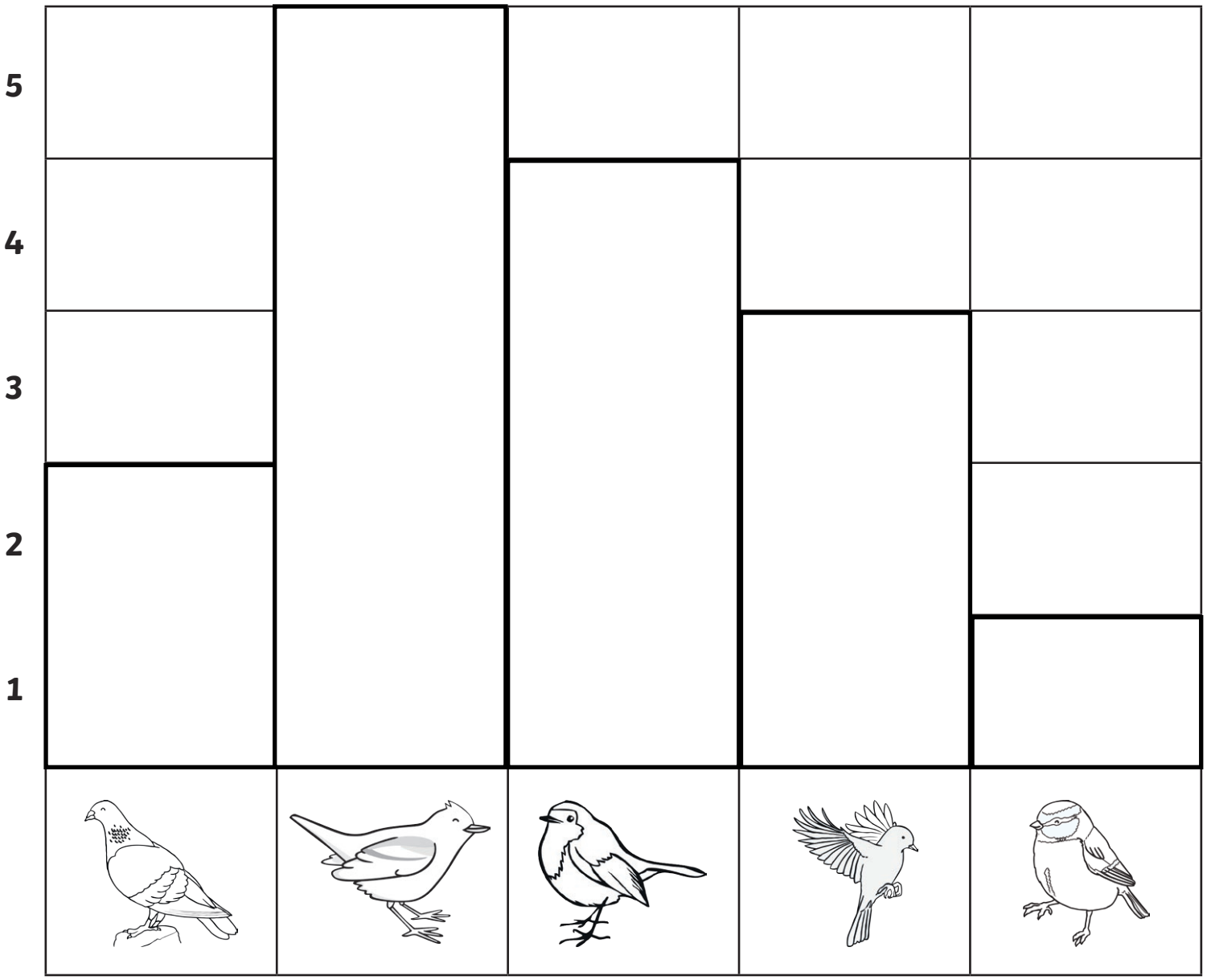

1. 5 Chaffinch, 4 Robins, 1 Blue tit, 3 Magpie, 2 Pigeon.
2. 15
3. Chaffinch
4. Blue Tit
5. 2
6. 3
7. 7
8. 9